Naming video worksheet.

Give the semi-structural formula and draw the skeletal structural formula

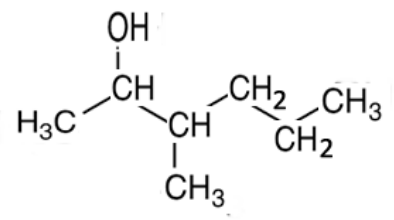

Give the semi-structural formula and draw the skeletal structural formula

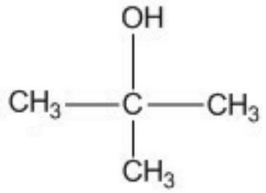

Give the semi-structural formula and draw the skeletal structural formula

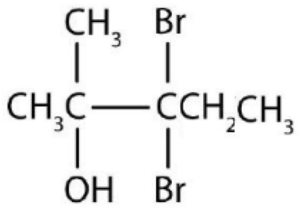

Give the semi-structural formula and draw the skeletal structural formula

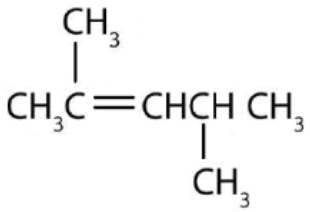

Give the semi-structural formula and draw the skeletal structural formula

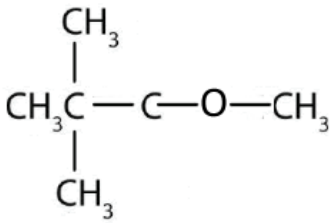

Give the name of the molecule and draw the skeletal structural formula

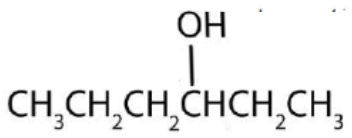

Give the semi-structural formula and name the molecule

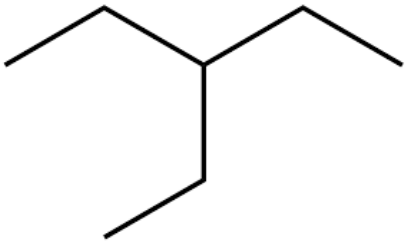

Name the molecule and draw the skeletal structural formula

$CH_3CH_2CH_2COOCH_2CH_3$

Name the molecule and give its semi-structural formula

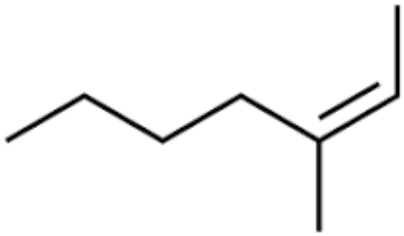

Name the molecule and give its semi-structural formula

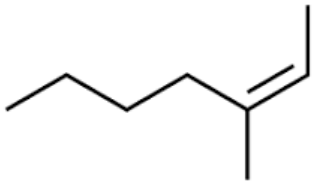